SuperKid.pl

Klocki

Policz, z ilu klocków zbudowano każdy domek. Uzupełnij podpisy pod obrazkami, wklejając właściwe liczby w okienka.

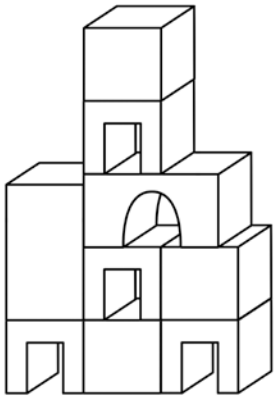

BUDOWLA Z

KLOCKÓW.

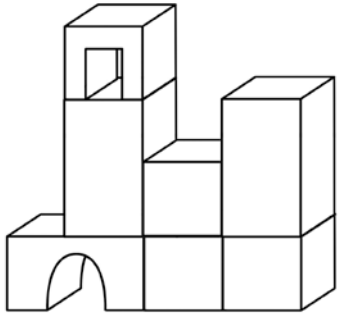

BUDOWLA Z

KLOCKÓW.

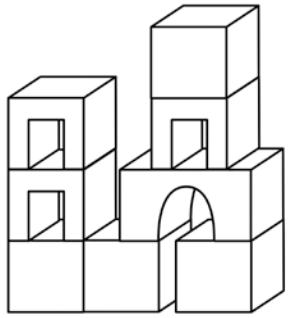

BUDOWLA Z

KLOCKÓW.

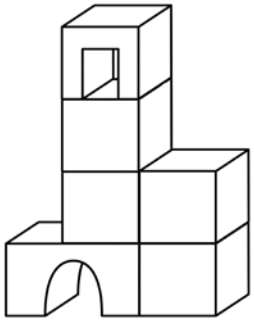

BUDOWLA Z

KLOCKÓW.

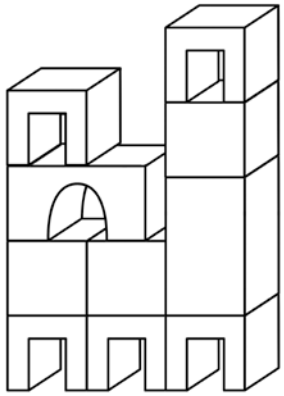

BUDOWLA Z

KLOCKÓW.

5 6 7 8 9 10

Copyright©SuperKid.pl

źródło: **www.superkid.pl**